PE Test (A Basic Book Heraldry Test)

This is a basic test of book heraldry given to members of the College of Heralds of the West Kingdom. If you wish your test scored, please send it to the College address given in the Page with a stamped, self-addressed envelope. If you are on the roster of the College, or wish to be added to the roster, please give your modern name and email. You may wish to prepare yourself before taking the test, but you are on your honor not to use books during the test.

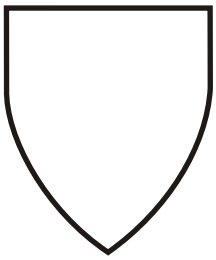

Name:_____ Email: _____

1) Everyone in the Society is entitled to a name and a device. Write your name:

_____, and give the blazon and emblazon of your device if you have one (even if they are not registered).

_____

2) The "tinctures" are divided into colors (C), metals (M), and there are other (O) ways of coloring fields and charges. Mark each of these with the appropriate category, and translate into English.

Azure	_____	_____	Or	_____	_____
Gules	_____	_____	Vair	_____	_____
Pean	_____	_____	Argent	_____	_____
Potent	_____	_____	Purpure	_____	_____
Vert	_____	_____	Ermine	_____	_____
Sable	_____	_____	Proper	_____	_____

3) There are various ways of dividing a field. Draw the divisions described below.

Per Pale

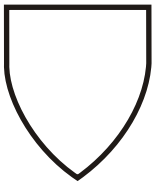

Per Bend

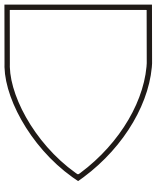

Per Fess

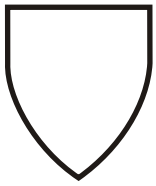

Per Bend Sinister

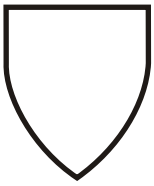

Per Chevron

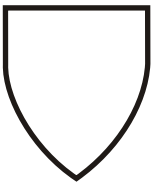

Per Pall

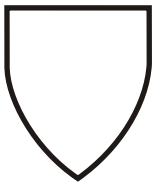

Per Saltire

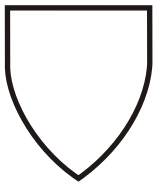

Gyronny

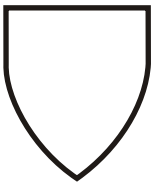

Checky

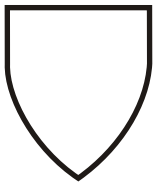

Bendy

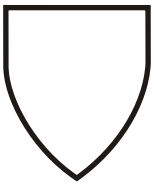

Quarterly

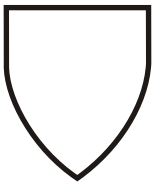

Barry

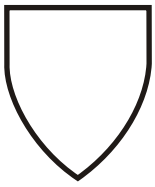

4) Lines of division do not have to be straight. Name the following complex lines.

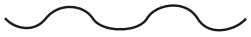

_____

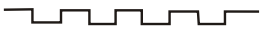

_____

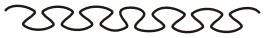

_____

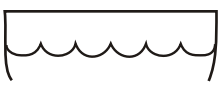

_____

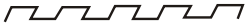

_____

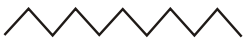

_____

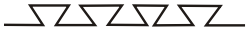

_____

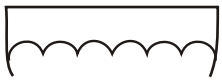

_____

5)

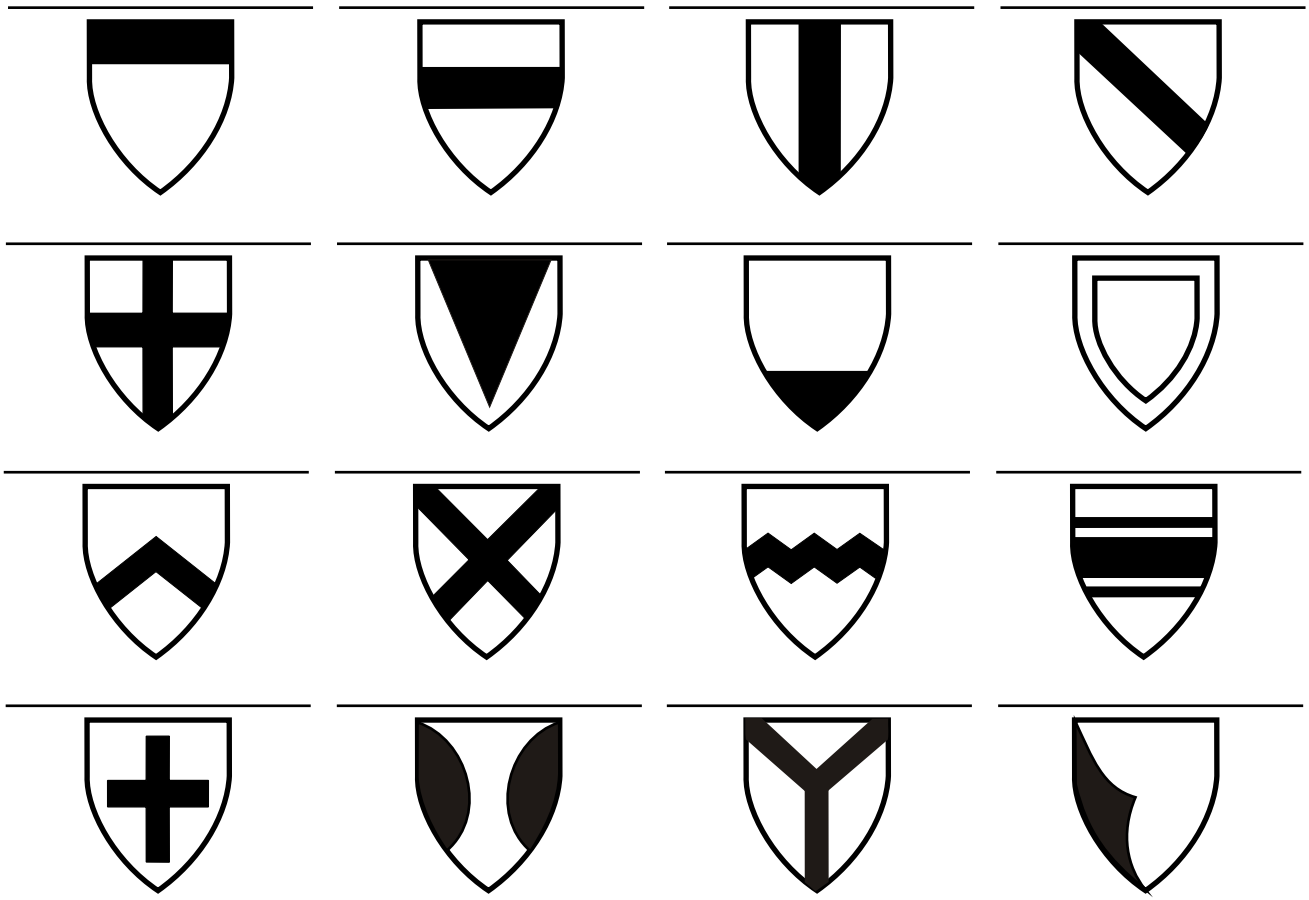

Identify the following Ordinaries, Subordinaries, and variations.

6)

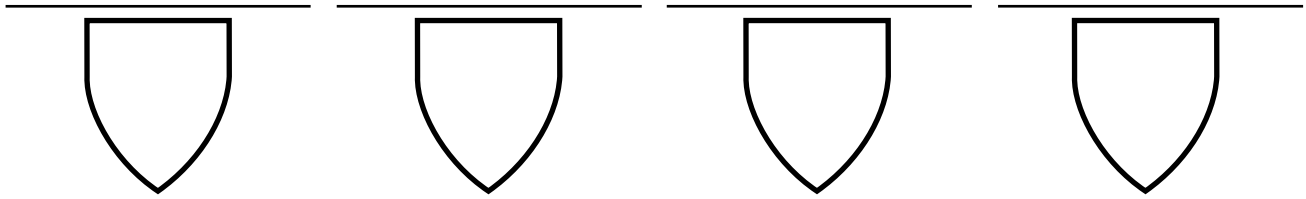

Name and draw four different types of crosses.

7) Who are the following devices registered to? Give the correct blazons.

To: _____

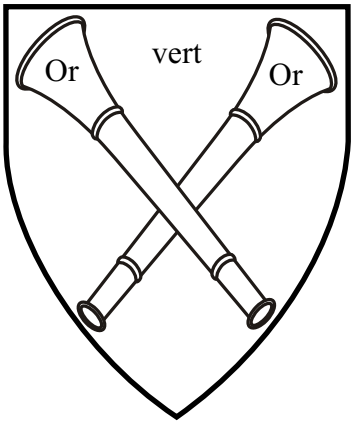

To: _____

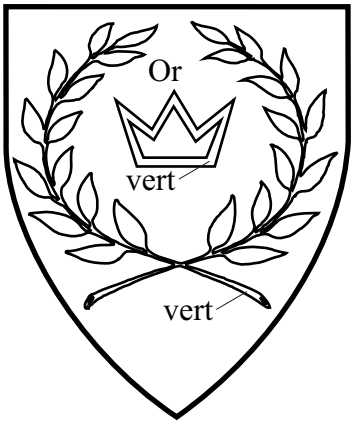

8) Draw the following charges.

Label	Fret	Mascle	Orle
Mullet	Fountain	Sun	Pheon
Escallop	Crescent	Cinquefoil	Lozenge

9)

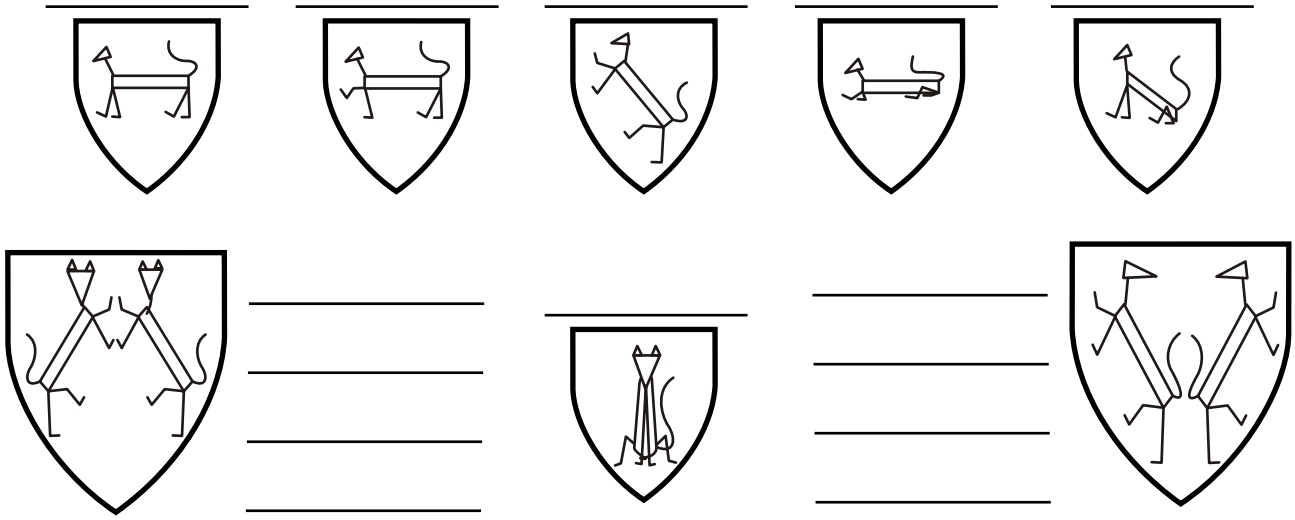

Assume that the stick figures shown below are lions. Name their positions.

10) Emblazon the devices whose blazons are given below. Artistic ability does not count. Clarity does.

Per pale argent and gules a fret and a chief counterchanged

Azure, a sword proper between flaunches Or.

Vert, on a fess engrailed between two eagles argent, three torteaux.

Or, a unicorn rampant azure, on a chief indented purpure three fleurs-de-lys Or.